Name Date

CREATING DOT PLOTS SHEET 2

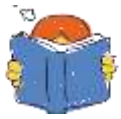

1) This data shows the number of books read in a month by a group of students.

Books read	3	5	1	4	9	7	5	3	6	10	0
	9	4	2	6	5	3	6	5	2	4	1

a)

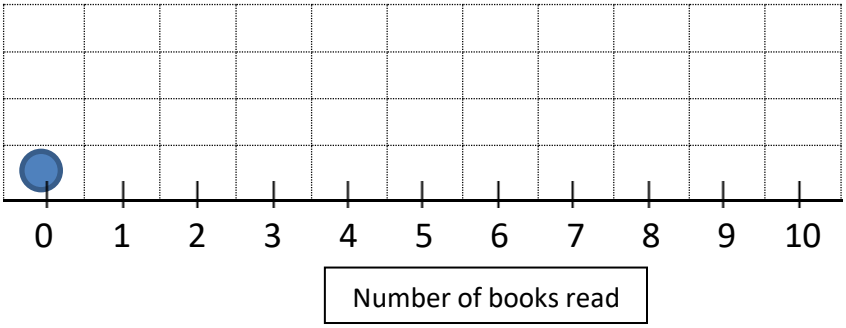

Use the data to complete the dot plot to show these results.

b) Complete the missing information in the table below:

Mode books read	Median books read	Range

2) This data shows the height of a group of children in the soccer team.

Height (inches)	59	62	59	60	58	59	62	58	64	56	63

a)

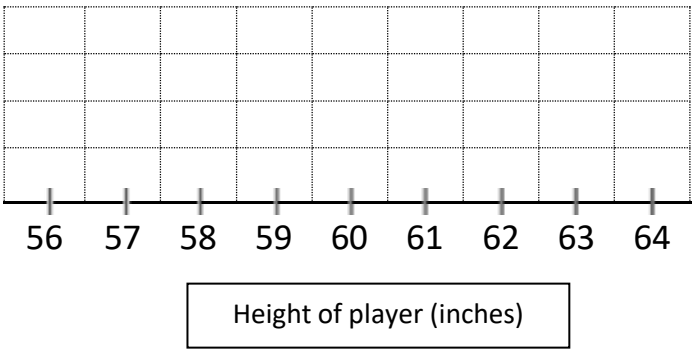

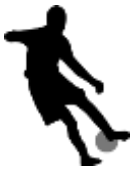

Use the information to draw a box plot showing this data.

b) Complete the missing information in the table below:

Median height	Range of heights	Mean height

Free Math sheets, Math games and Math help
MATH-SALAMANDERS.COM

Name Date

CREATING DOT PLOTS SHEET 2 ANSWERS

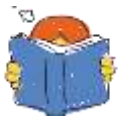

1) This data shows the number of books read in a month by a group of students.

Books read	3	5	1	4	9	7	5	3	6	10	0
	9	4	2	6	5	3	6	5	2	4	1

a)

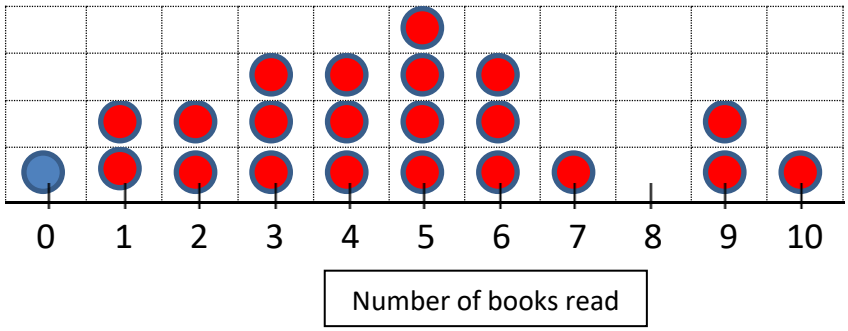

Use the data to complete the dot plot to show these results.

b) Complete the missing information in the table below:

Mode books read	Median books read	Range
5	4.5	10 books

2) This data shows the height of a group of children in the soccer team.

Height (inches)	59	62	59	60	58	59	62	58	64	56	63

a)

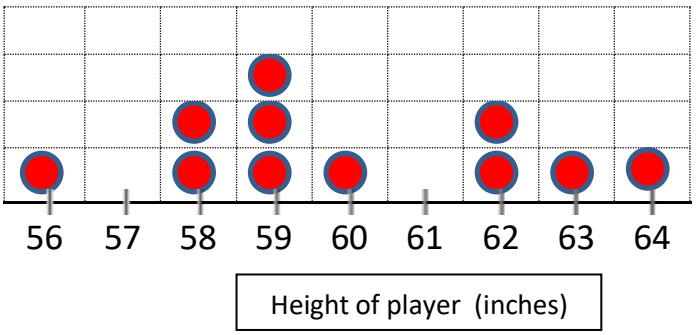

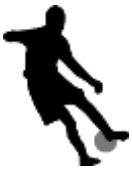

Use the information to draw a box plot showing this data.

b) Complete the missing information in the table below:

Median height	Range of heights	Mean height
59 inches	8 inches	60 inches

Free Math sheets, Math games and Math help
MATH-SALAMANDERS.COM