Name Date

THANKSGIVING PICTURE PUZZLE 1B

Each Thanksgiving picture has a value shown in the boxes below.

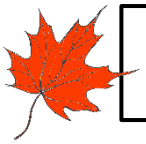 5

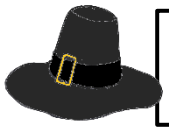 2

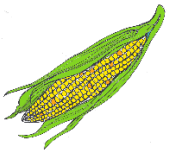 4

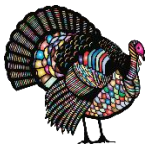 3

Work out the total of each horizontal and vertical line of this puzzle.

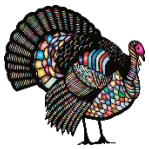	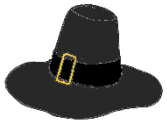	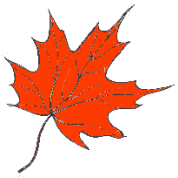	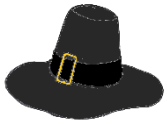	= 12
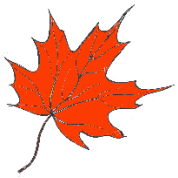	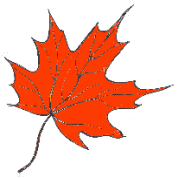	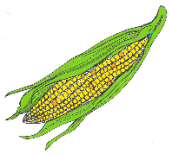	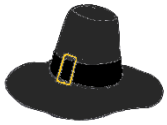	= _____
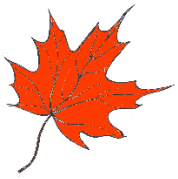	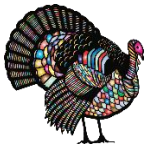	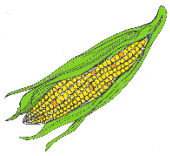	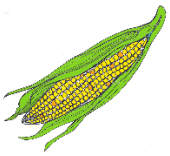	= _____
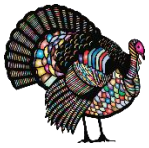	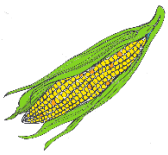	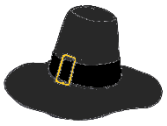	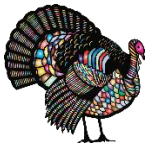	= _____

= _____ = _____ = _____ = _____

Free Math sheets, Math games and Math help
MATH-SALAMANDERS.COM

Name Date

THANKSGIVING PICTURE PUZZLE 1B ANSWERS

Each Thanksgiving picture has a value shown in the boxes below.

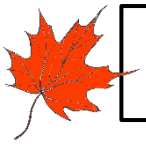 5

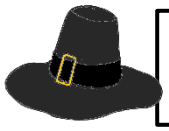 2

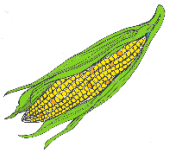 4

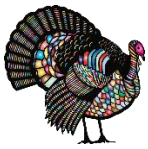 3

Work out the total of each horizontal and vertical line of this puzzle.

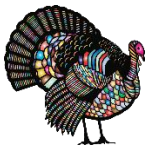	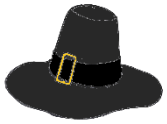	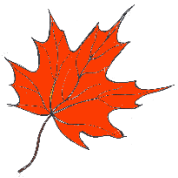	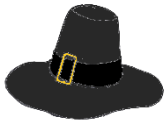	= 12
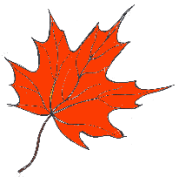	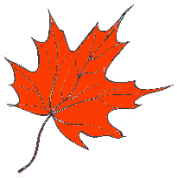	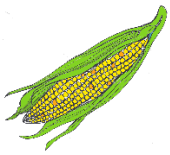	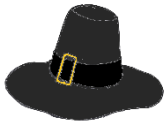	= 16
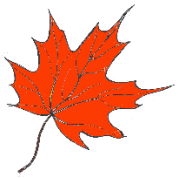	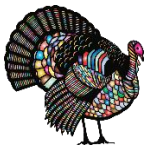	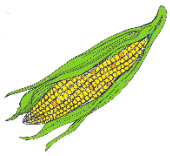	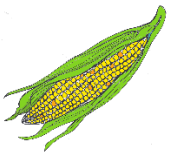	= 16
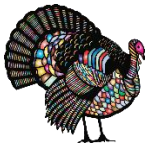	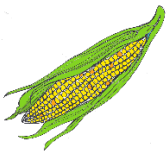	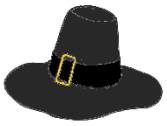	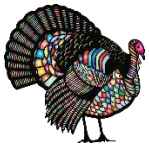	= 12

= 16 = 14 = 15 = 11

Free Math sheets, Math games and Math help
MATH-SALAMANDERS.COM