Name Date

SPRING COUNT AND GRAPH 2B

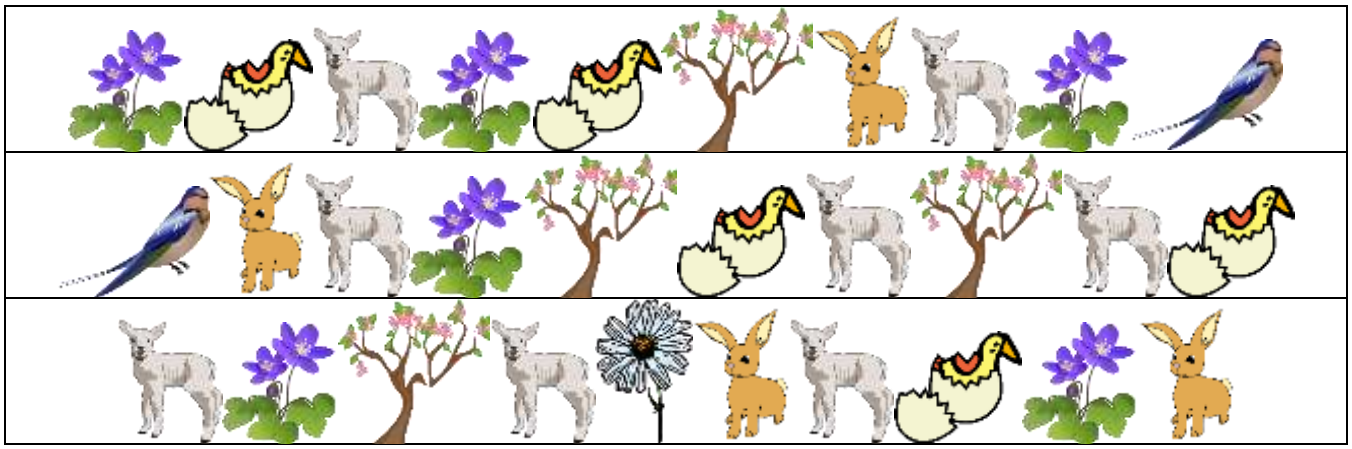

Count the number of each picture and shade the graph to show the correct amount.

8							
7							
6							
5							
4							
3							
2							
1							
	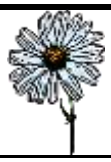	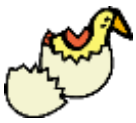	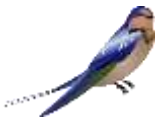	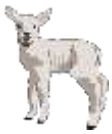	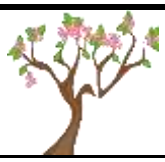	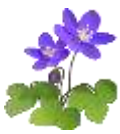	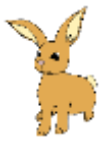

Free Math sheets, Math games and Math help
MATH-SALAMANDERS.COM

Name Date

SPRING COUNT AND GRAPH 2B ANSWERS

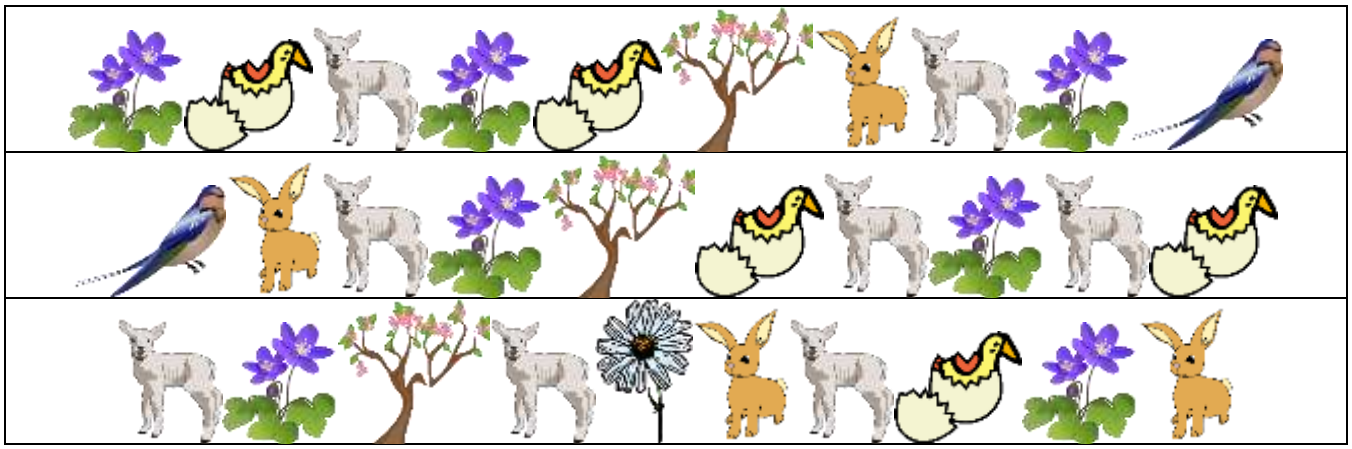

Count the number of each picture and shade the graph to show the correct amount.

8							
7							
6							
5							
4							
3							
2							
1							
	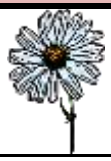	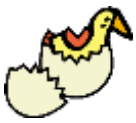	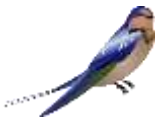	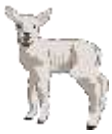	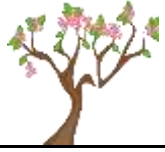	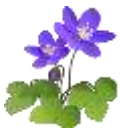	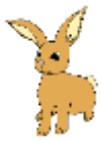

Free Math sheets, Math games and Math help
MATH-SALAMANDERS.COM

Name Date