Name Date

CHRISTMAS FRACTIONS OF OBJECTS 4

Use your fraction skills to shade in the correct number of each of the Christmas pictures.

1) 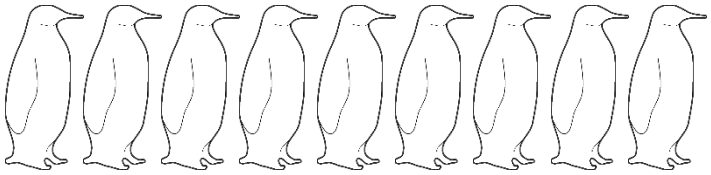

Shade $\frac{2}{3}$ *blue.*

2) 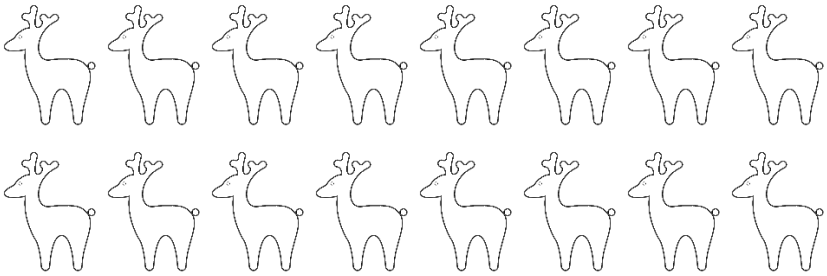

Shade $\frac{3}{8}$ *brown.*

3) 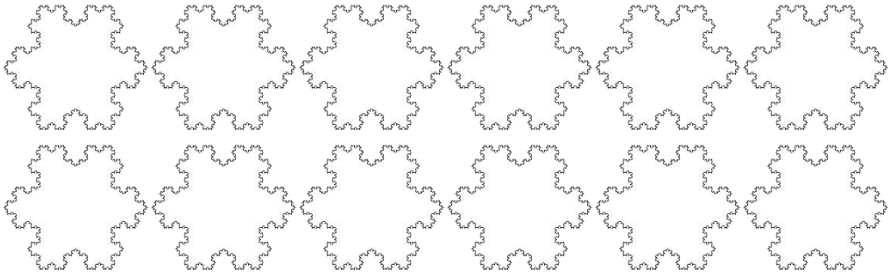

Shade $\frac{5}{6}$ *orange.*

4) 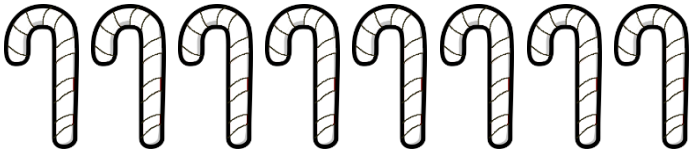

Shade $\frac{3}{4}$ *red.*

5) 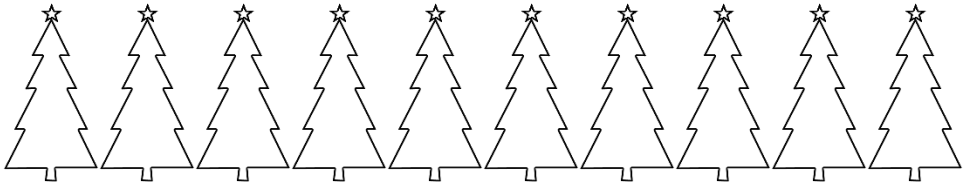

Shade $\frac{2}{5}$ *green.*

6) 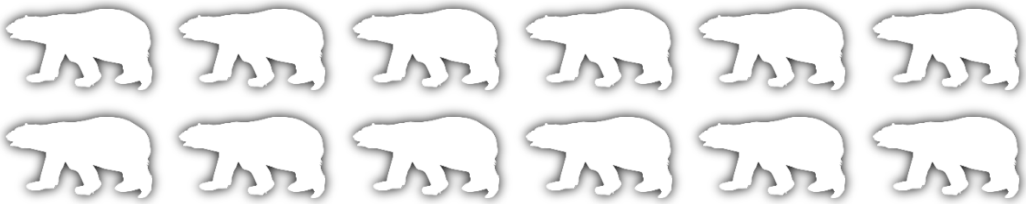

Shade $\frac{2}{3}$ *purple.*

7) 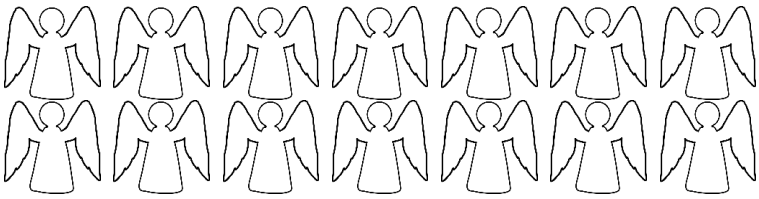

Shade $\frac{4}{7}$ *yellow.*

Free Math sheets, Math games and Math help
MATH-SALAMANDERS.COM

Name Date

CHRISTMAS FRACTIONS OF OBJECTS 4 ANSWERS

1) 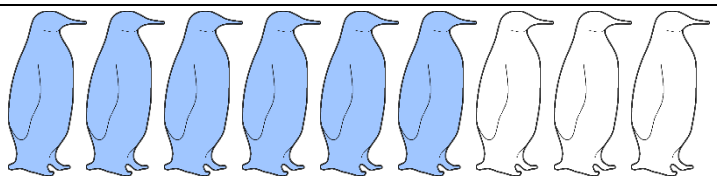

Shade $\frac{2}{3}$ *blue.*

2) 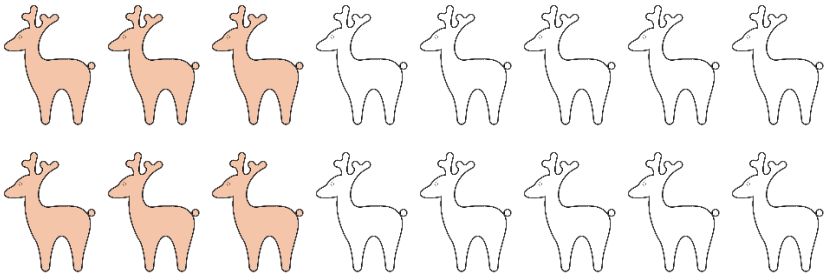

Shade $\frac{3}{8}$ *brown.*

3) 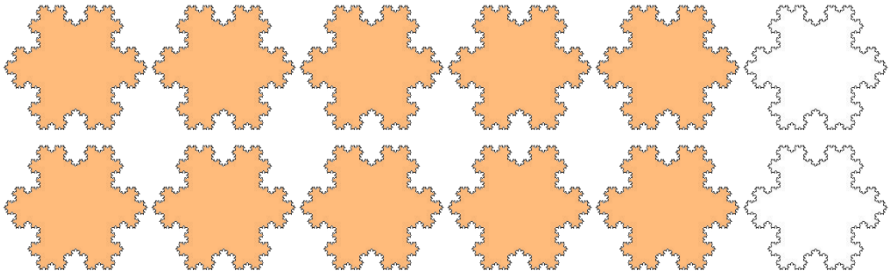

Shade $\frac{5}{6}$ *orange.*

4) 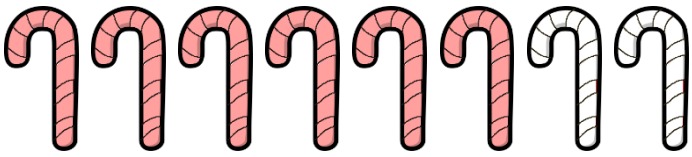

Shade $\frac{3}{4}$ *red.*

5) 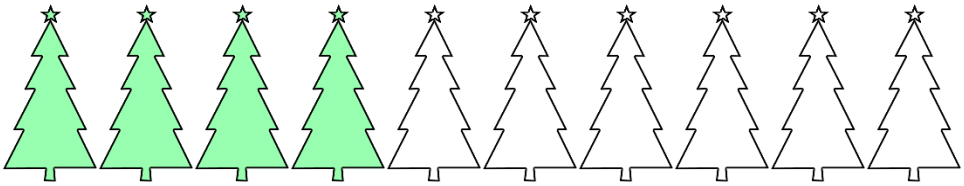

Shade $\frac{2}{5}$ *green.*

6) 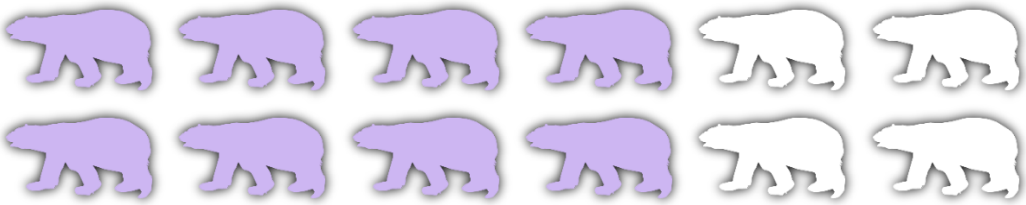

Shade $\frac{2}{3}$ *purple.*

7) 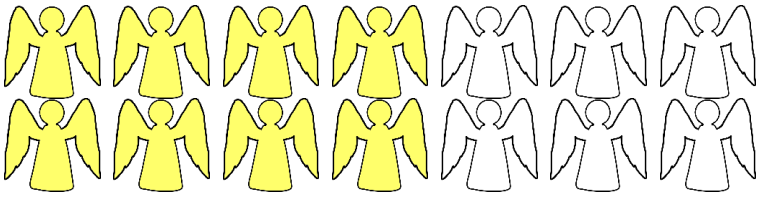

Shade $\frac{4}{7}$ *yellow.*

Free Math sheets, Math games and Math help
MATH-SALAMANDERS.COM