Name Date

CHRISTMAS FRACTIONS OF OBJECTS 3

Use your fraction skills to shade in the correct number of each of the Christmas pictures.

1) 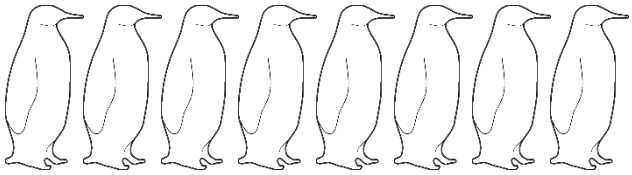

Shade $\frac{3}{8}$ *gray.*

2) 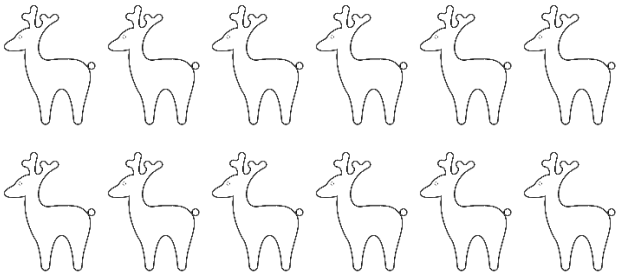

Shade $\frac{1}{4}$ *brown.*

3) 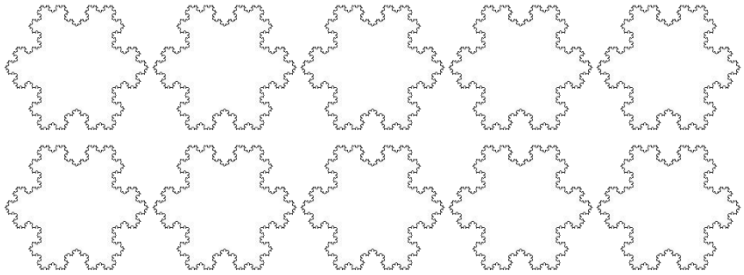

Shade $\frac{7}{10}$ *blue.*

4) 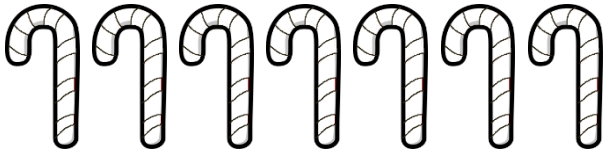

Shade $\frac{4}{7}$ *orange.*

5) 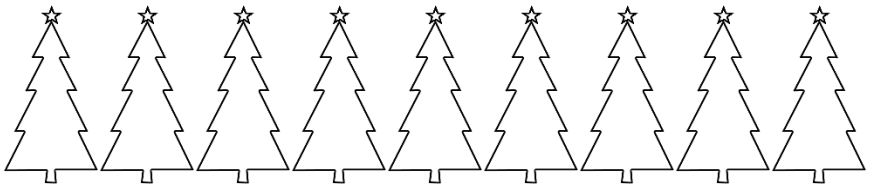

Shade $\frac{1}{3}$ *green.*

6) 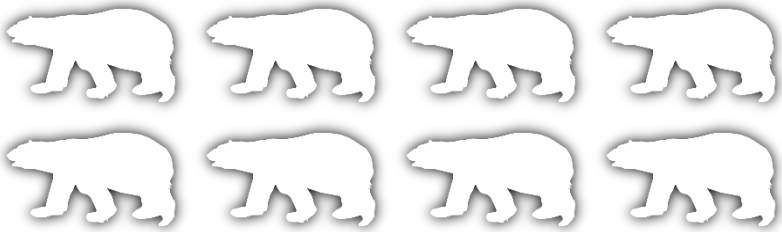

Shade $\frac{3}{4}$ *brown.*

7) 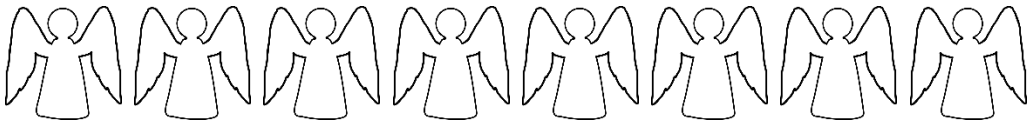

Shade $\frac{5}{8}$ *yellow.*

Name Date

CHRISTMAS FRACTIONS OF OBJECTS 3 ANSWERS

1) 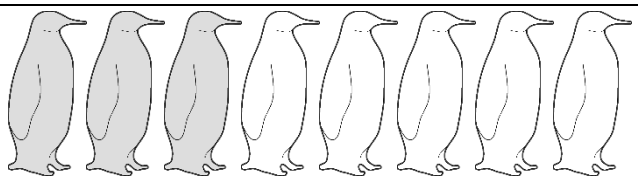

Shade $\frac{3}{8}$ *gray.*

2) 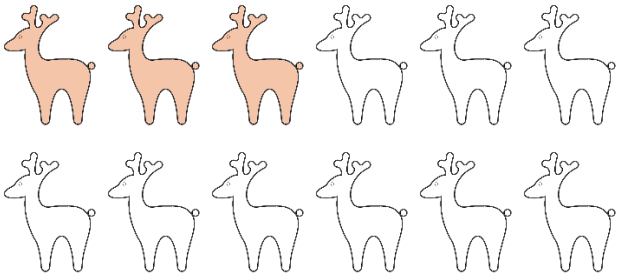

Shade $\frac{1}{4}$ *brown.*

3) 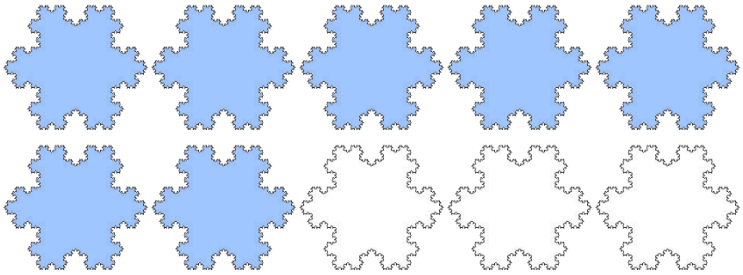

Shade $\frac{7}{10}$ *blue.*

4) 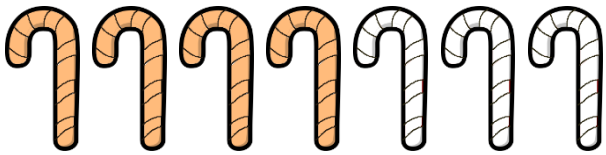

Shade $\frac{4}{7}$ *orange.*

5) 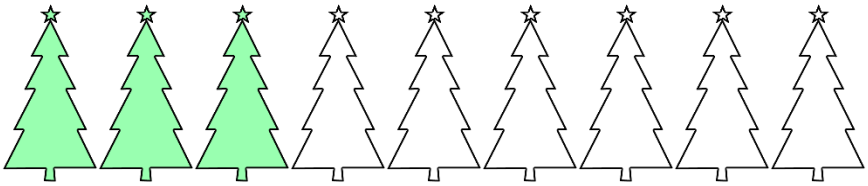

Shade $\frac{1}{3}$ *green.*

6) 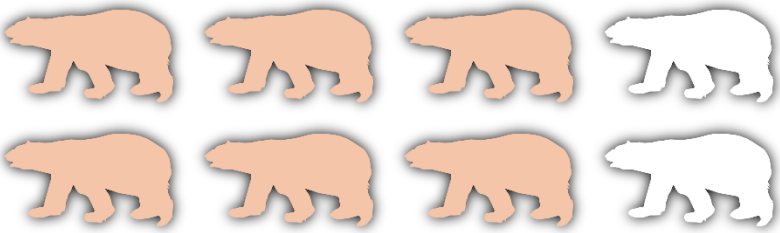

Shade $\frac{3}{4}$ *brown.*

7) 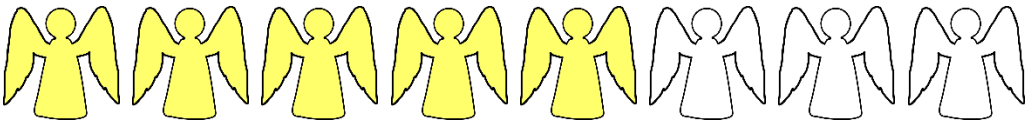

Shade $\frac{5}{8}$ *yellow.*