Name Date

# CHRISTMAS NUMBER SENTENCES UP TO 10 SHEET 1

*Shade in the Christmas pictures and then fill in the missing number facts.*

1) 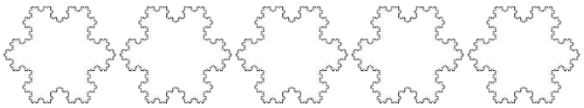

*Shade 3 yellow.*

How many left? 5 – 3 = ___ How many in all? 3 + ___ = ___

2) 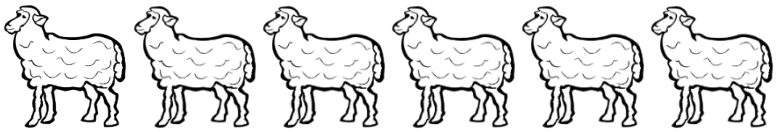

*Shade 2 blue.*

How many left? 6 – 2 = ___ How many in all? 2 + ___ = ___

3) 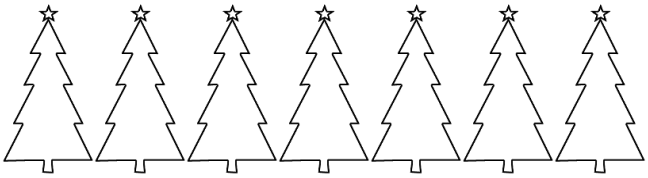

*Shade 4 green.*

How many left? 7 – 4 = ___ How many in all? 4 + ___ = ___

4) 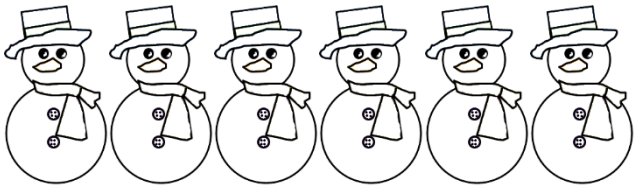

*Shade 5 orange.*

How many left? 6 – 5 = ___ How many in all? 5 + ___ = ___

5) 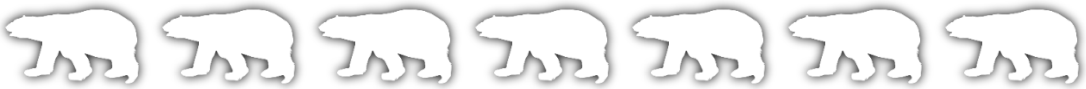

*Shade 1 purple.*

How many left? 7 – 1 = ___ How many in all? 1 + ___ = ___

6) 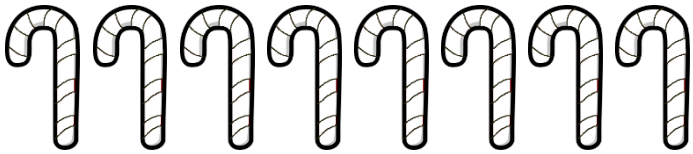

*Shade 4 red.*

How many left? 8 – 4 = ___ How many in all? 4 + ___ = ___

Free Math sheets, Math games and Math help
MATH-SALAMANDERS.COM

Name Date

# CHRISTMAS NUMBER SENTENCES UP TO 10 SHEET 1 ANSWERS

1) 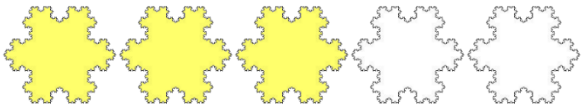

*Shade 3 yellow.*

How many left? 5 – 3 = 2 How many in all? 3 + 2 = 5

2) 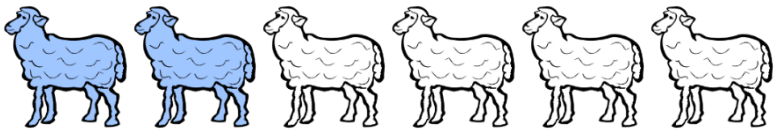

*Shade 2 blue.*

How many left? 6 – 2 = 4 How many in all? 2 + 4 = 6

3) 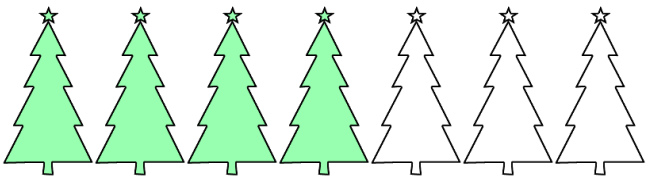

*Shade 4 green.*

How many left? 7 – 4 = 3 How many in all? 4 + 3 = 7

4) 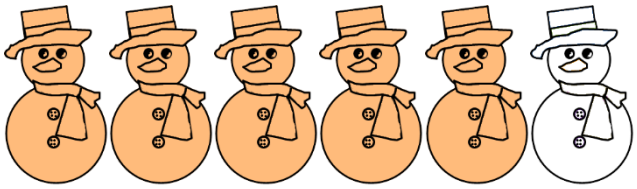

*Shade 5 orange.*

How many left? 6 – 5 = 1 How many in all? 5 + 1 = 6

5) 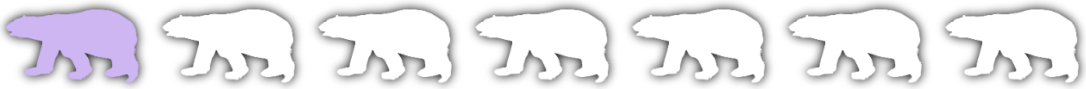

*Shade 1 purple.*

How many left? 7 – 1 = 6 How many in all? 1 + 6 = 7

6) 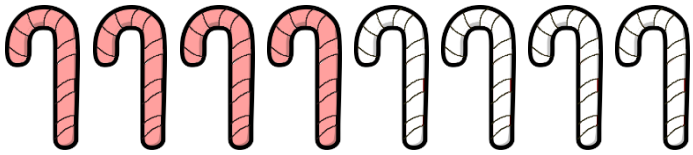

*Shade 4 red.*

How many left? 8 – 4 = 4 How many in all? 4 + 4 = 8

Free Math sheets, Math games and Math help
MATH-SALAMANDERS.COM