Name Date

CAPTAIN'S SQUARE PUZZLE 6

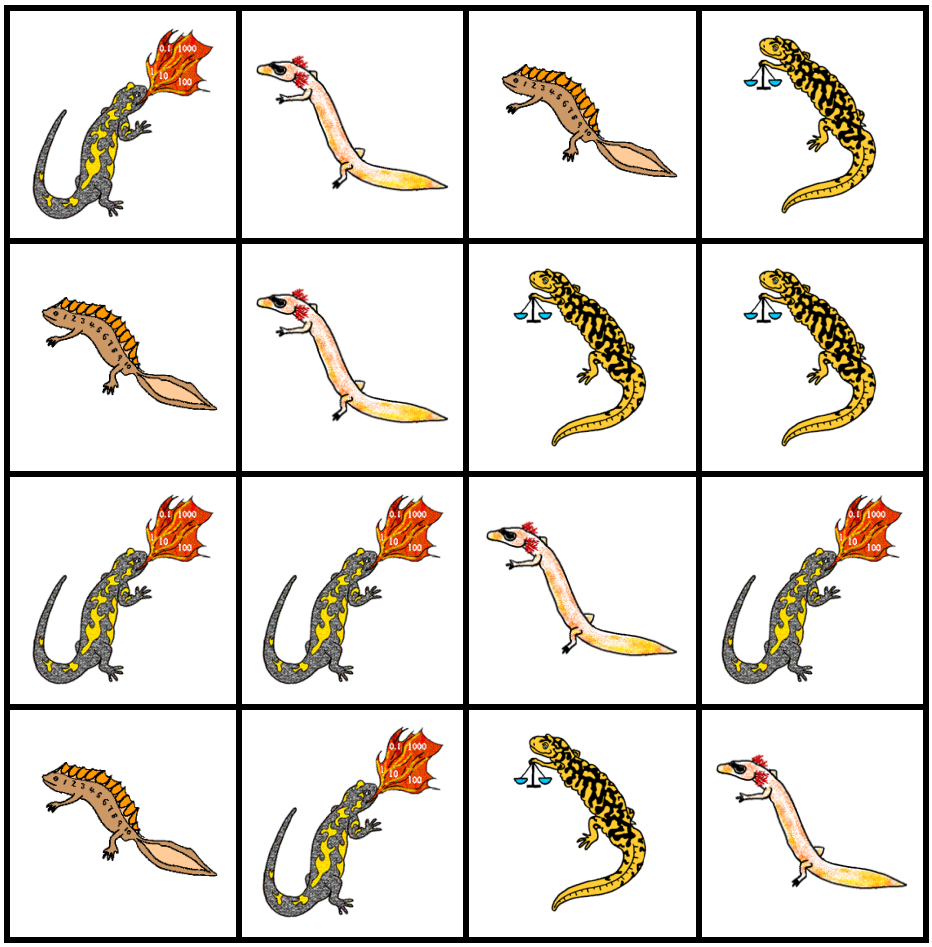

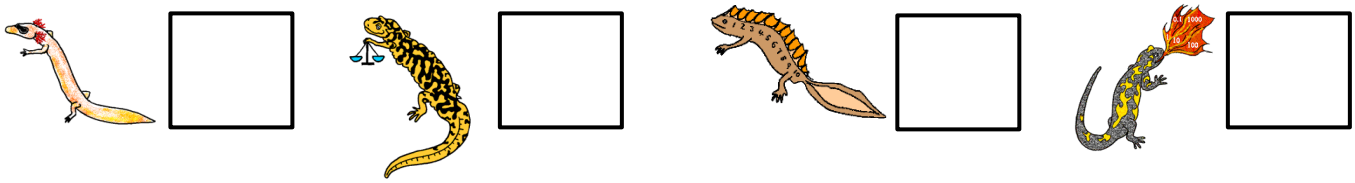

Each salamander is worth a **different** integer value from -5 to 5.

The total of each horizontal and vertical line of salamanders is worked out for you.

= -4

= -3

= 2

= -4

= -6 = -4 = -3 = 4

How much is each salamander worth?

Free Math sheets, Math games and Math help
MATH-SALAMANDERS.COM

Name Date

CAPTAIN'S SQUARE PUZZLE 6 ANSWERS

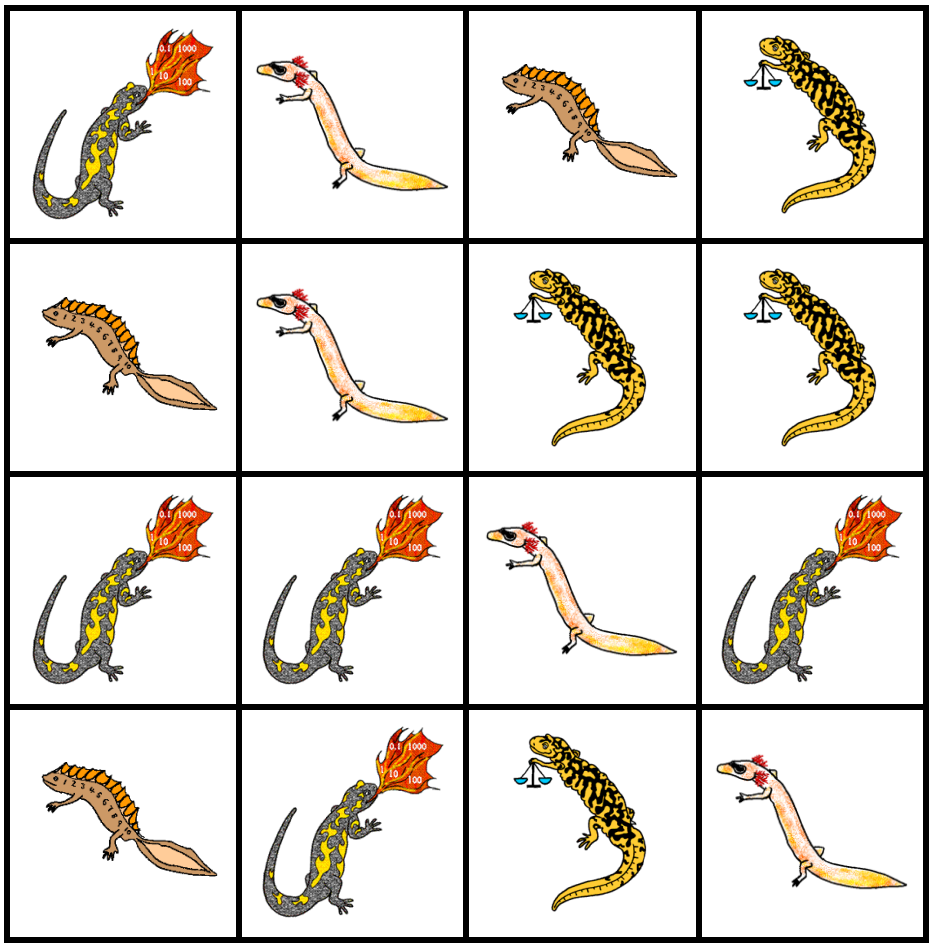

Each salamander is worth a **different** integer value from -5 to 5.

The total of each horizontal and vertical line of salamanders is worked out for you.

= -4

= -3

= 2

= -4

= -6 = -4 = -3 = 4

How much is each salamander worth?

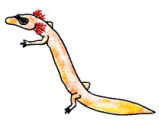

-4

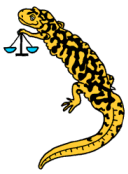

3

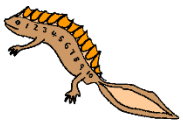

-5

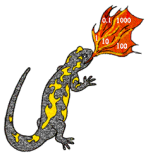

2

Free Math sheets, Math games and Math help
MATH-SALAMANDERS.COM