Name Date

COUNT AND TALLY SHEET 4 – BUG HUNT

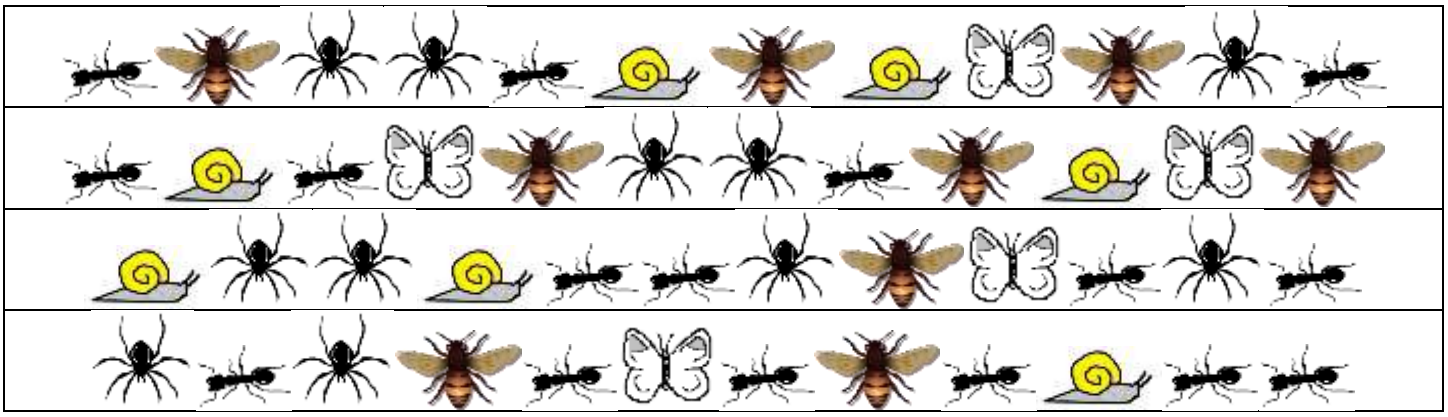

Count the number of bugs in each category and draw a tally for each one.
Tick them off as you count them.

	BUG TALLY	NUMBER
spider		
ant		
snail		
butterfly		
bee		

How many more spiders than butterflies? _____

Free Math sheets, Math games and Math help
MATH-SALAMANDERS.COM

Name Date

COUNT AND TALLY SHEET 4 ANSWERS

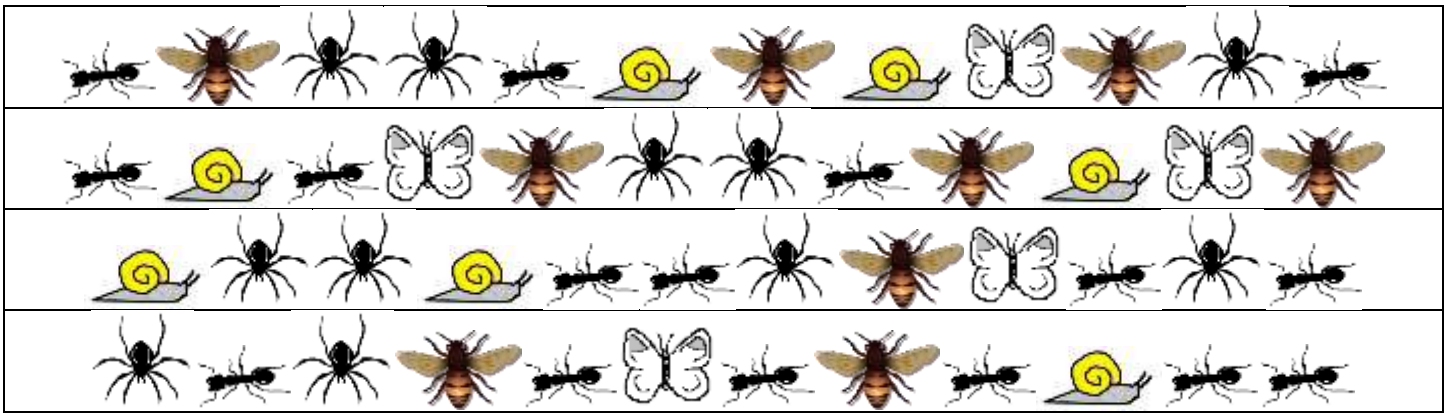

	TALLY	NUMBER
spider	~~IIII~~ ~~IIII~~ I	11
ant	~~IIII~~ ~~IIII~~ ~~IIII~~ I	16
snail	~~IIII~~ II	7
butterfly	~~IIII~~	5
bee	~~IIII~~ IIII	9

How many more spiders than snails were seen? 4