Name Date

COUNT AND TALLY SHEET 3

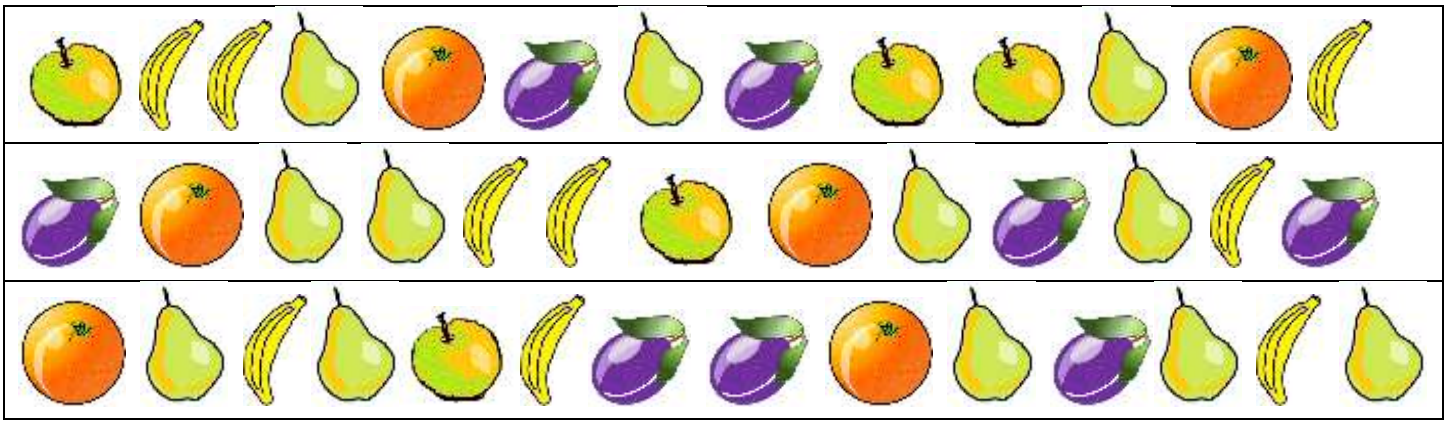

Count the number of fruit in each category and draw a tally for each one.
Tick them off as you count them.

	TALLY	NUMBER
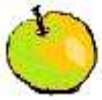		
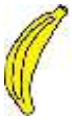		
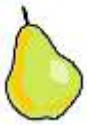		
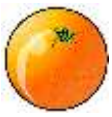		
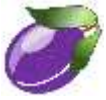		

How many more 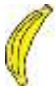 than 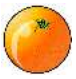 ? _____

Free Math sheets, Math games and Math help
MATH-SALAMANDERS.COM

Name Date

COUNT AND TALLY SHEET 3 ANSWERS

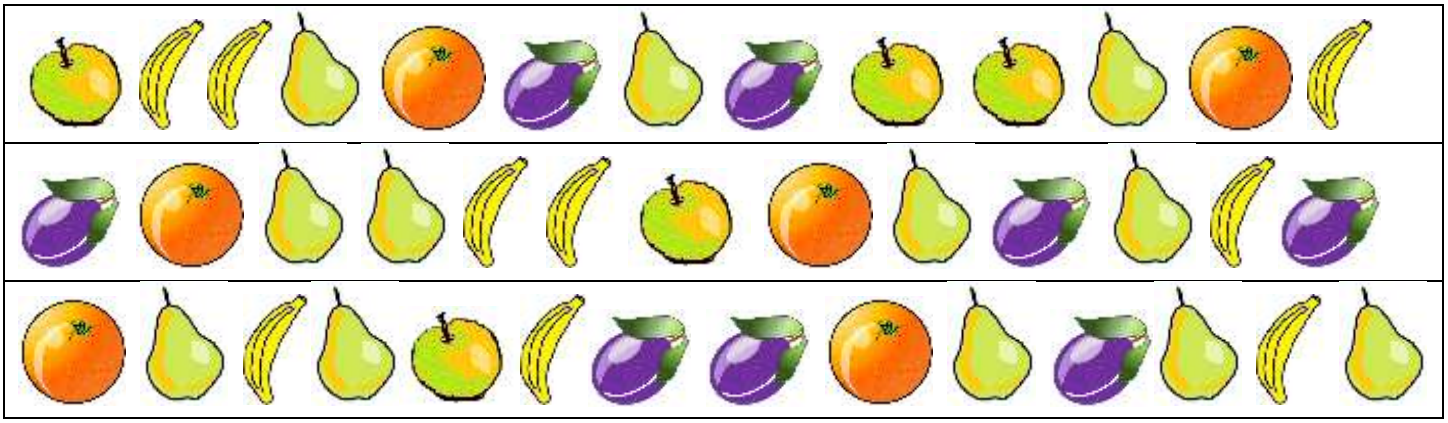

	TALLY	NUMBER
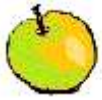	𝍸	5
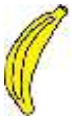	𝍸 IIII	9
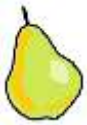	𝍸 𝍸 II	12
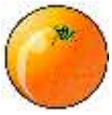	𝍸 I	6
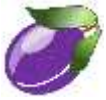	𝍸 III	8

How many more 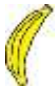 than 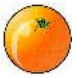 ? _____

Free Math sheets, Math games and Math help
MATH-SALAMANDERS.COM