Name Date

CREATING LINE PLOTS SHEET 5:2

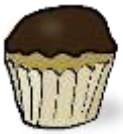

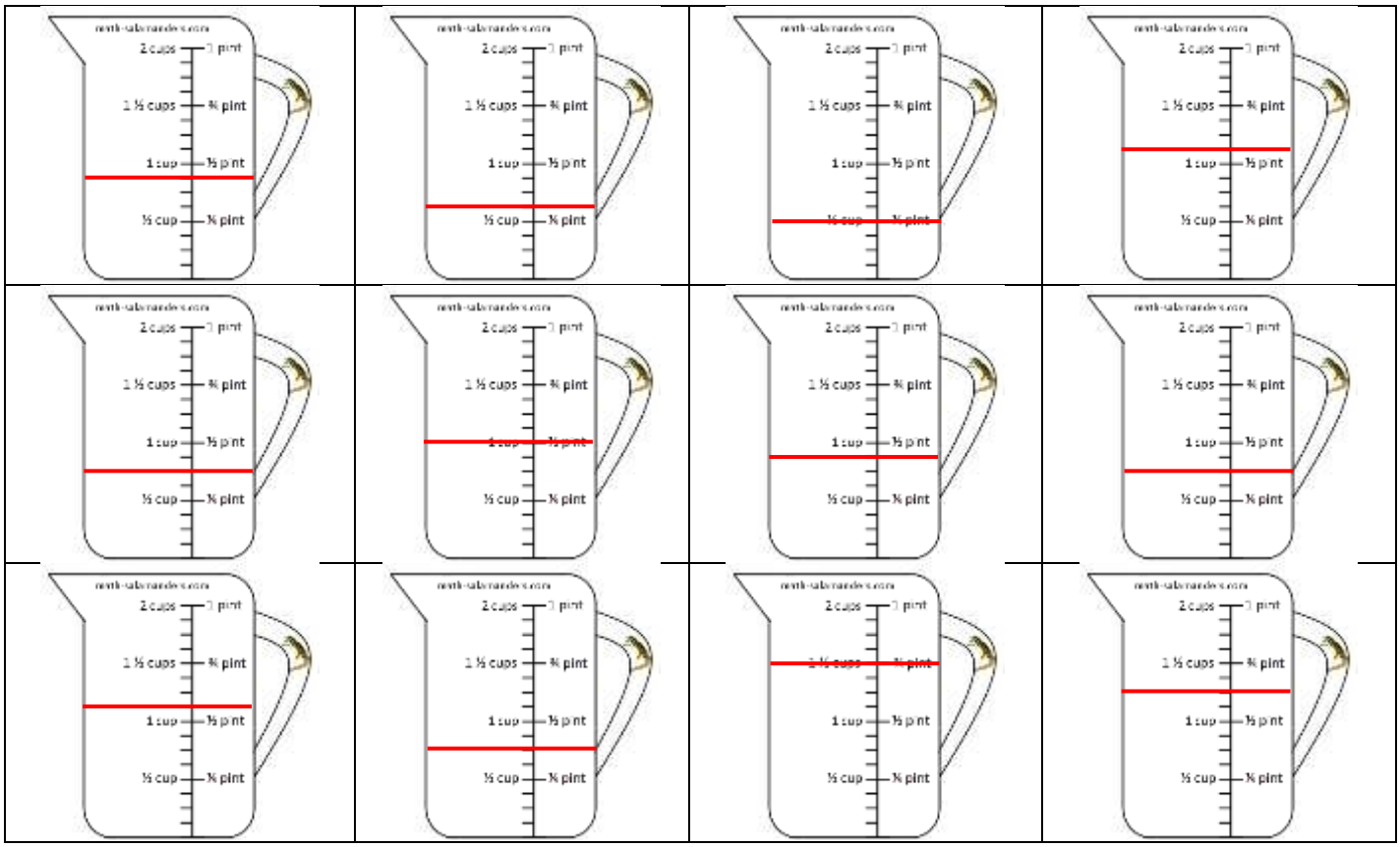

- Tyger is testing some muffin recipes.
- Each recipe uses a different amount of flour.
- The amounts are shown by the red lines on the measuring jugs.

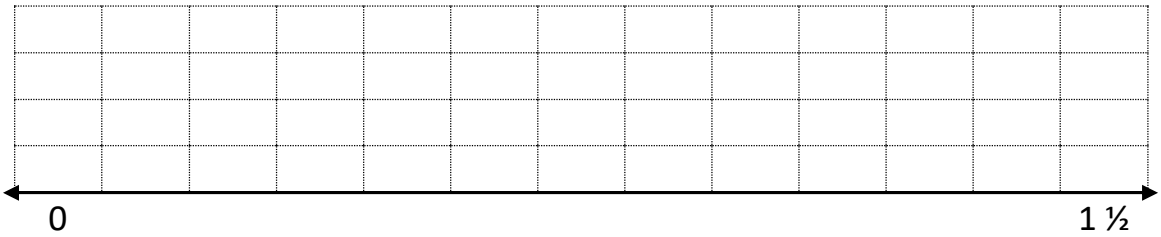

- Complete the numbered scale at the bottom of the line plot, showing the fractions in their simplest form.
- Draw a line plot to show the different amounts of flour needed in the muffin recipes.

Cups of flour used in muffin recipes

Free Math sheets, Math games and Math help
MATH-SALAMANDERS.COM

Name Date

CREATING LINE PLOTS SHEET 5:2 ANSWERS

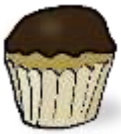

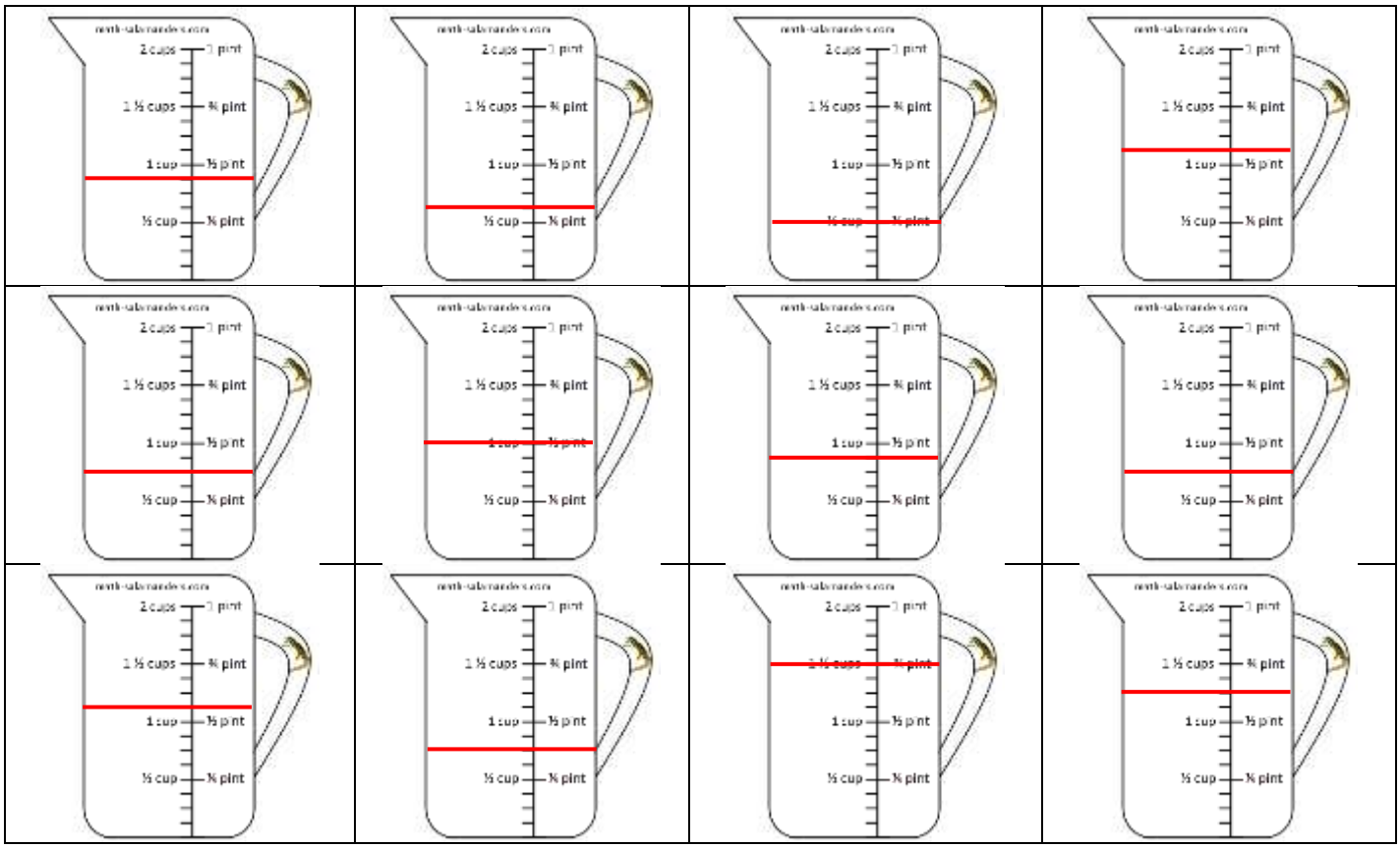

- Tyger is testing some muffin recipes.
- Each recipe uses a different amount of flour.
- The amounts are shown by the red lines on the measuring jugs.

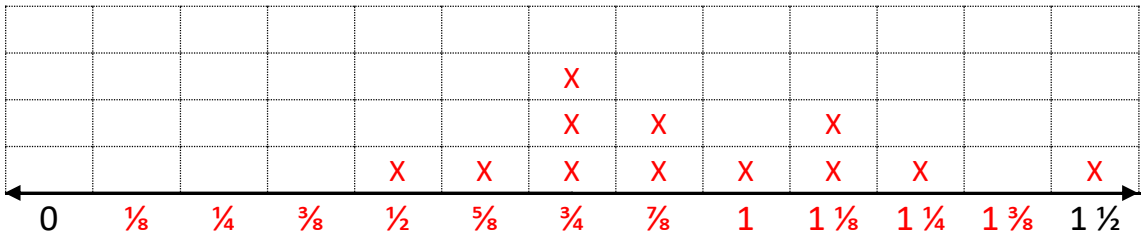

- Complete the numbered scale at the bottom of the line plot, showing the fractions in their simplest form.
- Draw a line plot to show the different amounts of flour needed in the muffin recipes.

Cups of flour used in muffin recipes

Free Math sheets, Math games and Math help
MATH-SALAMANDERS.COM