Name Date

CREATING LINE PLOTS SHEET 2:3

1)

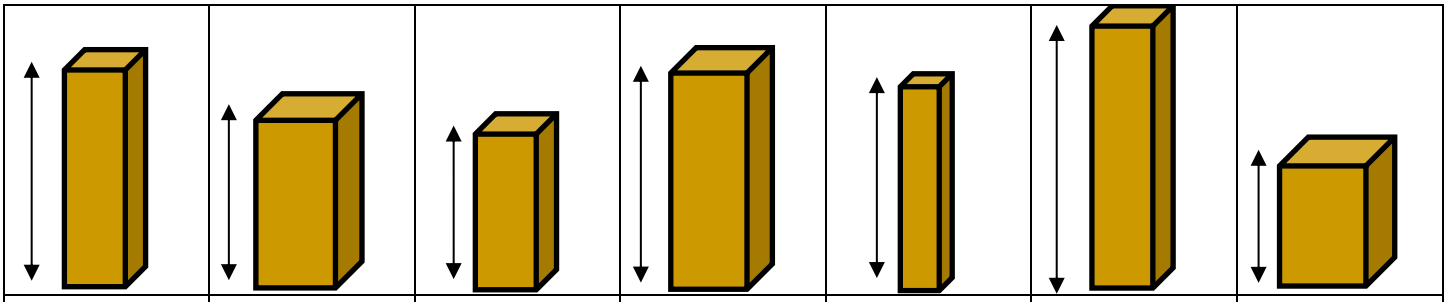

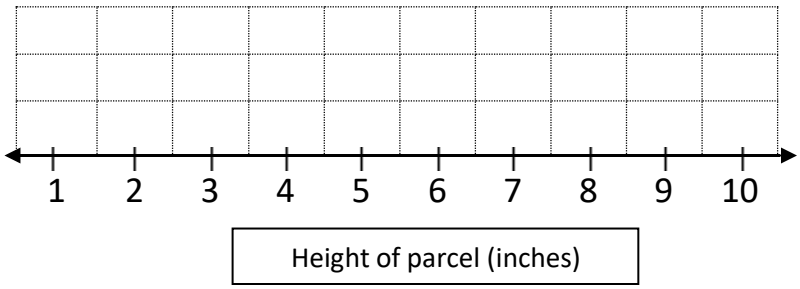

Create a line plot showing the height of the 7 parcels.

8 inches	6 inches	5 inches	8 inches	7 inches	10 inches	3 inches

2)

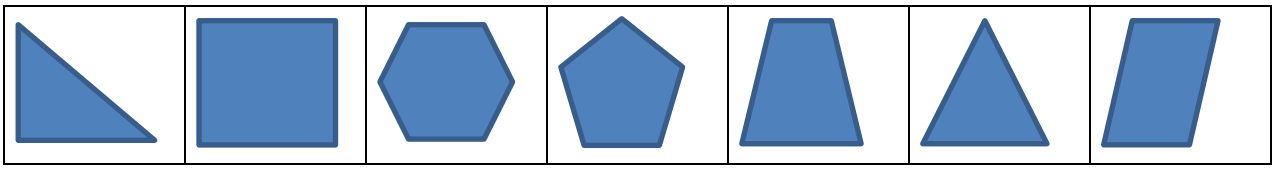

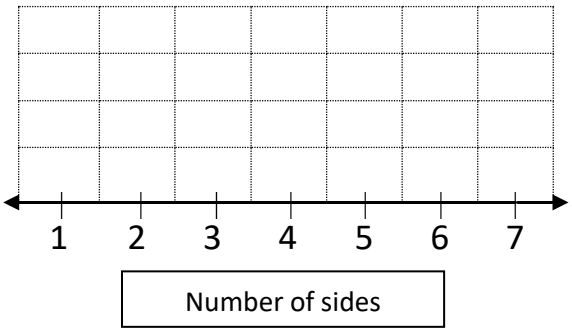

Create a line plot for the number of sides each shape has.

Free Math sheets, Math games and Math help
MATH-SALAMANDERS.COM

Name Date

CREATING LINE PLOTS SHEET 2:3 ANSWERS

1)

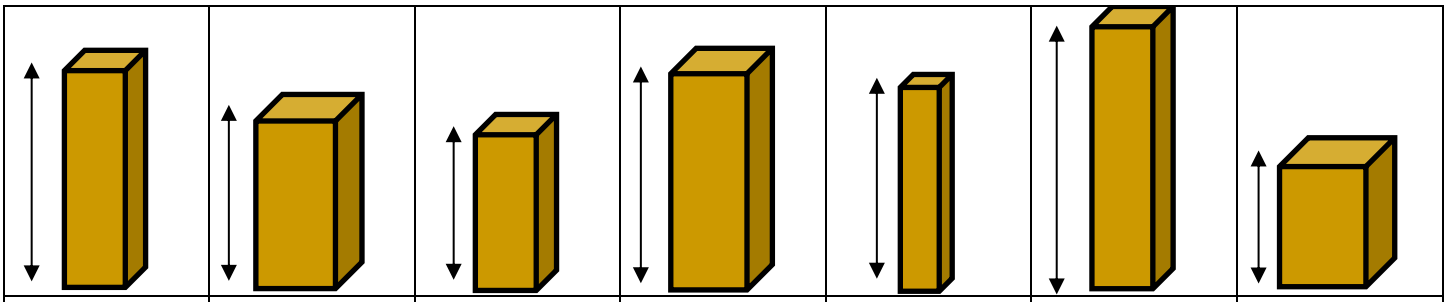

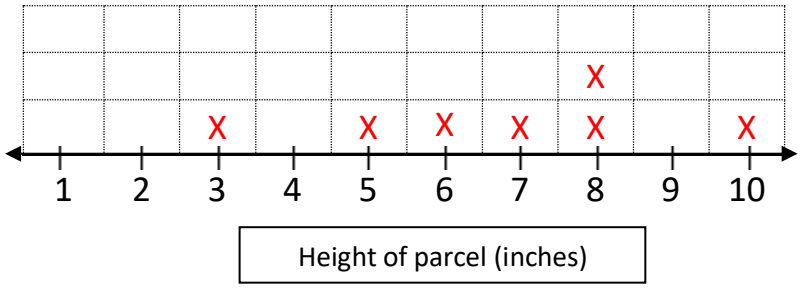

Create a line plot showing the height of the 7 parcels.

8 inches	6 inches	5 inches	8 inches	7 inches	10 inches	3 inches

2)

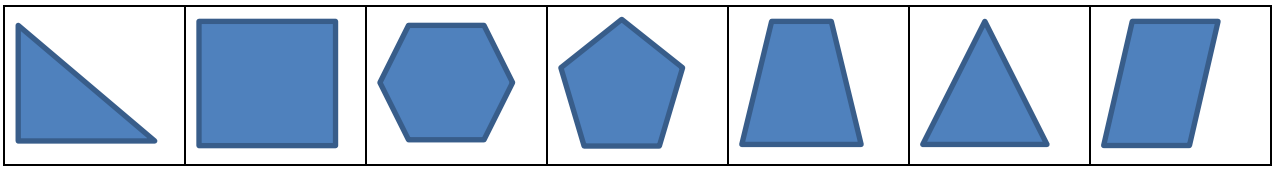

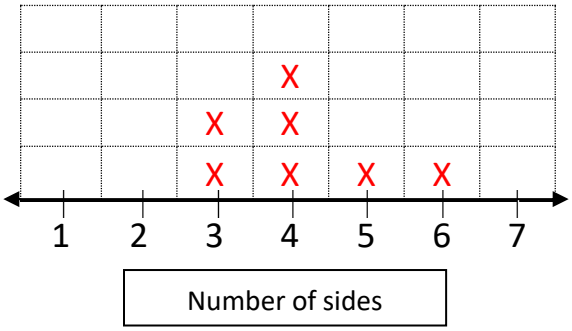

Create a line plot for the number of sides each shape has.

Free Math sheets, Math games and Math help
MATH-SALAMANDERS.COM