Name Date

LINE GRAPH WORKSHEET 4A TEMPERATURE

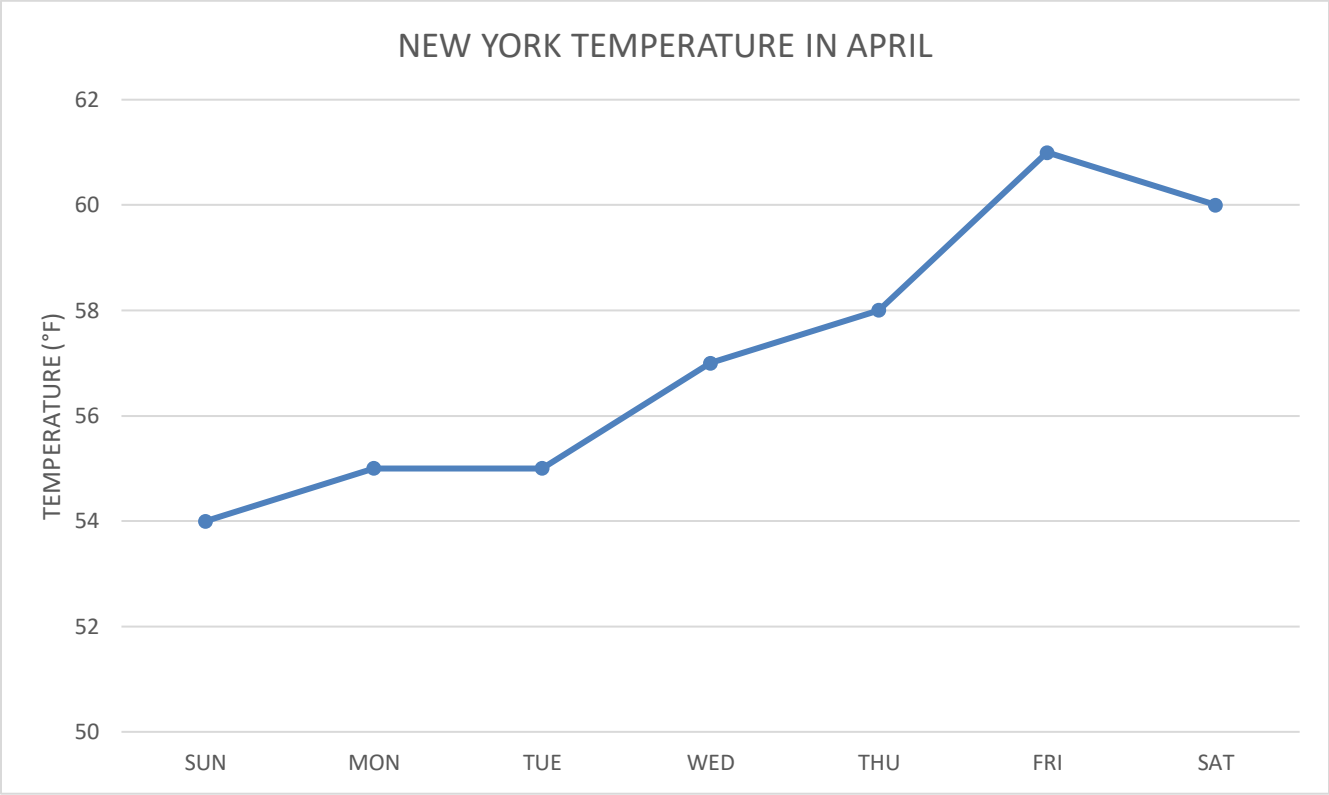

Tyger Salamander took the temperature every day in New York in April for a week.

Answer the following questions about the weather in New York.

1) Which day had the highest recorded temperature? _____
2) How much warmer was Thursday than Sunday? _____
3) How much colder was Tuesday than Saturday? _____
4) Which two consecutive days saw the biggest temperature rise? _____
5) Answer **true**, **false** or **can't tell** to each of the statements below:

a)	Each day during the week was warmer than the day before.	
b)	The first half of the week was cooler than the last half of the week.	
c)	The difference between the warmest and coldest day was 7°F.	
d)	Monday was a wetter day than Sunday.	

Free Math sheets, Math games and Math help
MATH-SALAMANDERS.COM

Name Date

LINE GRAPH WORKSHEET 4A TEMPERATURE ANSWERS

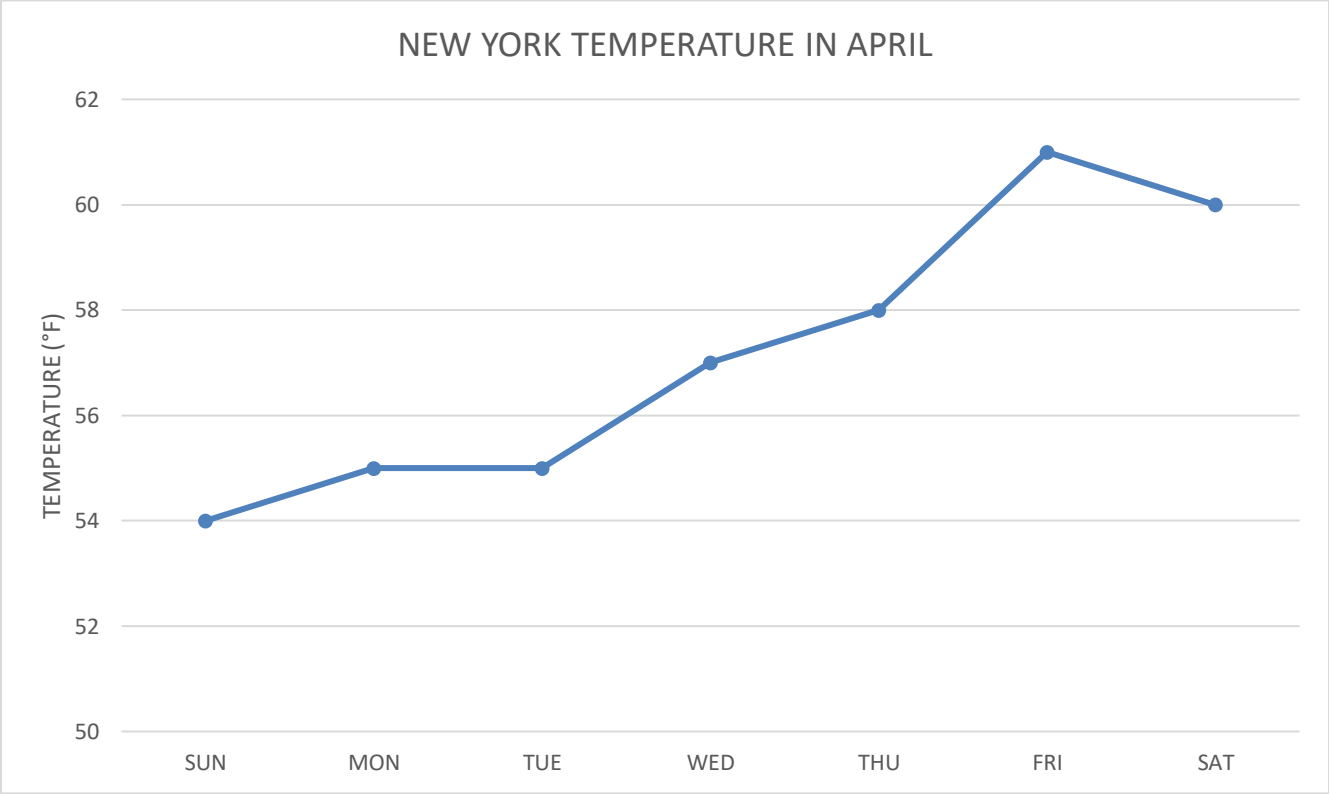

Answer the following questions about the weather in New York.

1) Which day had the highest recorded temperature? Friday
2) How much warmer was Thursday than Sunday? 4°F
3) How much colder was Tuesday than Saturday? 5°F
4) Which two consecutive days saw the biggest temperature rise? Thursday to Friday
5) Answer true, false or can't tell to each of the statements below:

a)	Each day during the week was warmer than the day before.	false
b)	The first half of the week was cooler than the last half of the week.	true
c)	The difference between the warmest and coldest day was 7°F.	true
d)	Monday was a wetter day than Sunday.	can't tell

Free Math sheets, Math games and Math help
MATH-SALAMANDERS.COM

Name Date