Name Date

DINOSAUR COUNT AND GRAPH 2

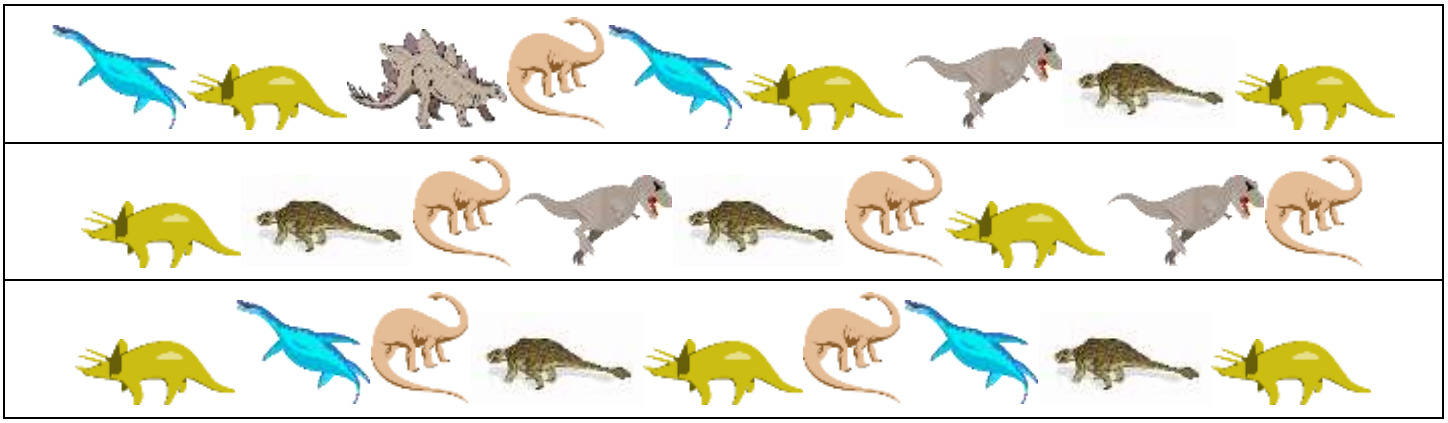

Count the number of each picture and shade the graph to show the correct amount.

8						
7						
6						
5						
4						
3						
2						
1						
	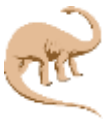	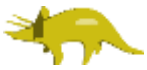	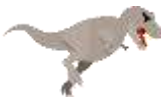	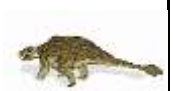	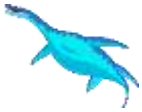	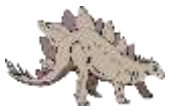

Free Math sheets, Math games and Math help
MATH-SALAMANDERS.COM

Name Date

DINOSAUR COUNT AND GRAPH 2 ANSWERS

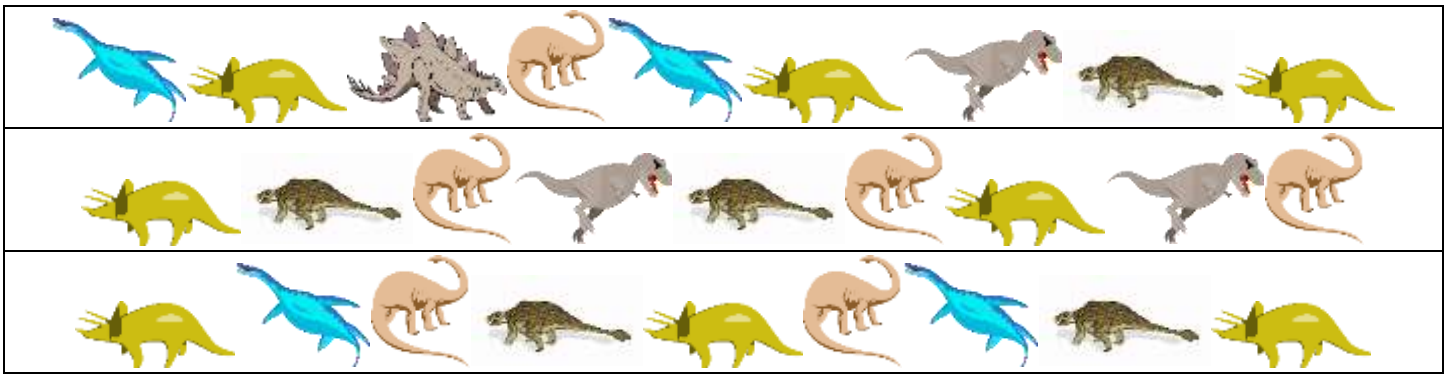

Count the number of each picture and shade the graph to show the correct amount.

8						
7						
6						
5						
4						
3						
2						
1						

Free Math sheets, Math games and Math help
MATH-SALAMANDERS.COM