Name Date

NUMBER LINE ADDITION & SUBTRACTION WITHIN 10 SHEET 2

Jump on or back along the number line to find the answer.

1)

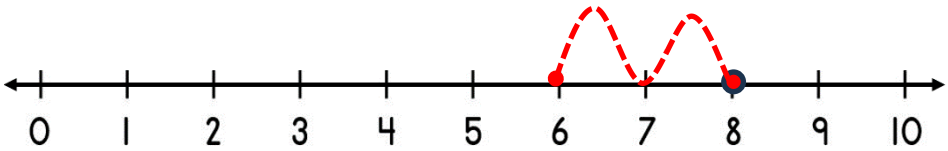

8 – 2 = ____

2)

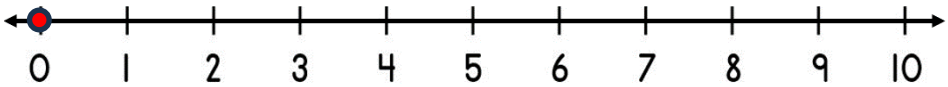

0 + 3 = ____

3)

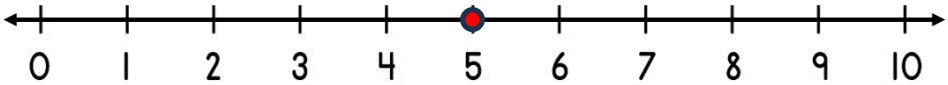

5 – 4 = ____

4)

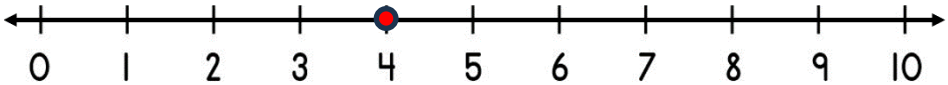

4 + 4 = ____

5)

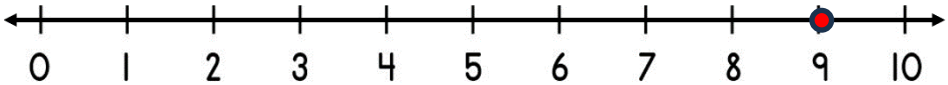

9 – 3 = ____

6)

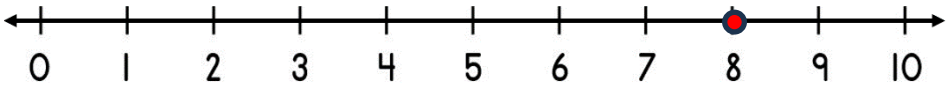

8 + 2 = ____

7)

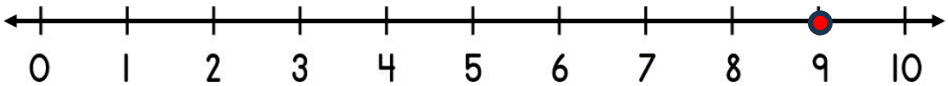

9 – 0 = ____

8)

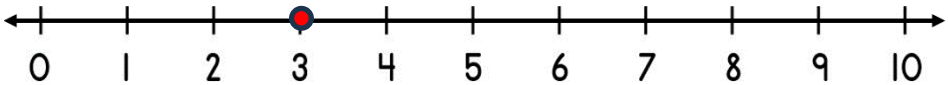

3 + 5 = ____

Free Math sheets, Math games and Math help
MATH-SALAMANDERS.COM

Name Date

NUMBER LINE ADDITION & SUBTRACTION WITHIN 10
SHEET 2 ANSWERS

1)

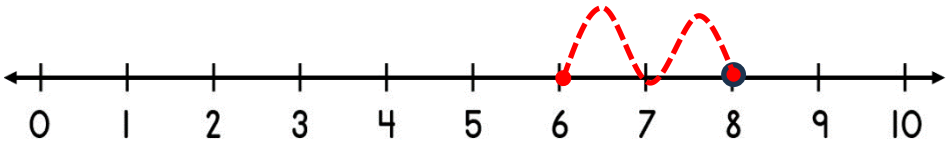

8 – 2 = 6

2)

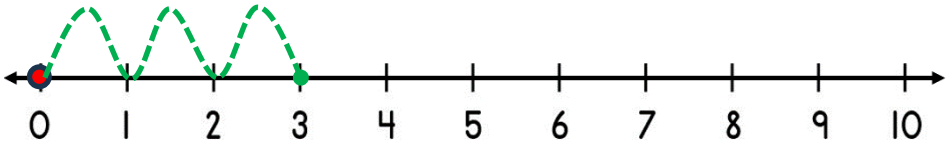

0 + 3 = 3

3)

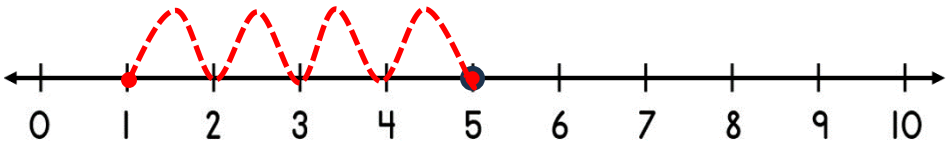

5 – 4 = 1

4)

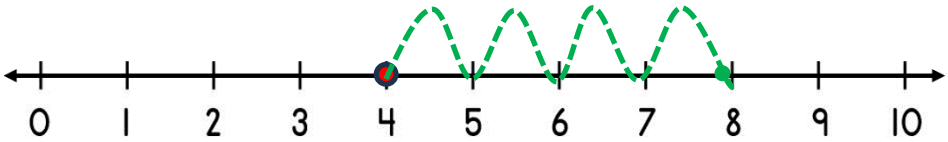

4 + 4 = 8

5)

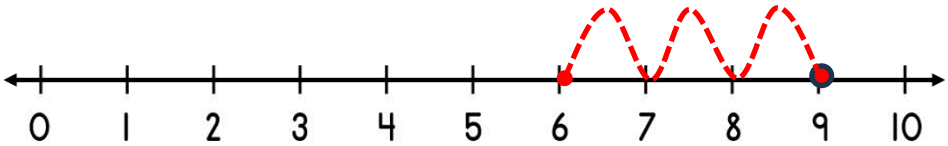

9 – 3 = 6

6)

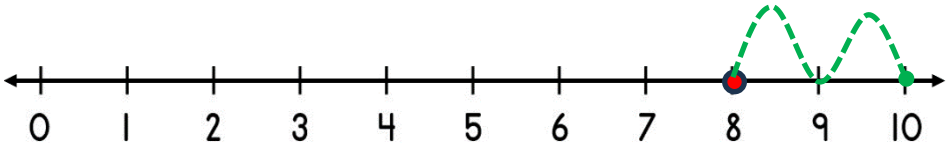

8 + 2 = 10

7)

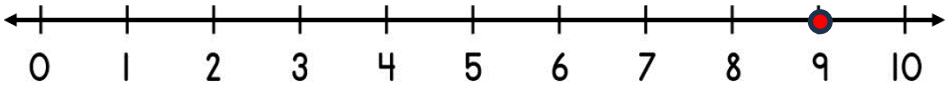

9 – 0 = 9

8)

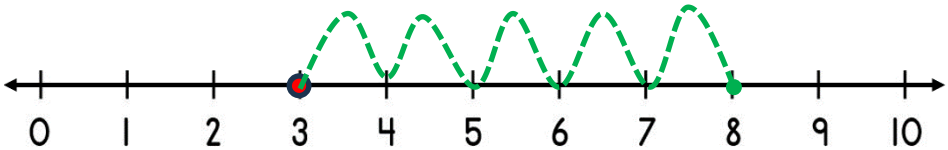

3 + 5 = 8

Free Math sheets, Math games and Math help
MATH-SALAMANDERS.COM